MATEMATİK

1. SINIF

Adı Soyadı : .....

Numarası : .....

Konu: Nesneleri Sayalım 2

Her kutudaki varlıkları sayalım. Kutunun altındaki rakamlardan bulup boyayalım.

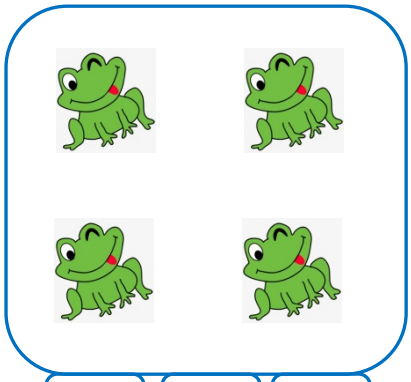

3 | 4 | 5

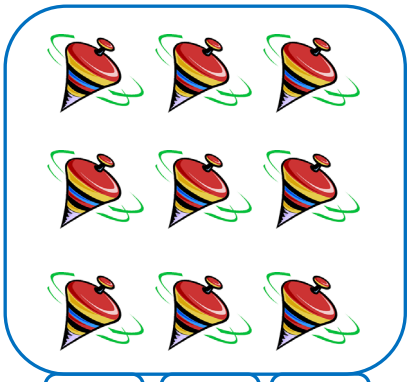

7 | 8 | 9

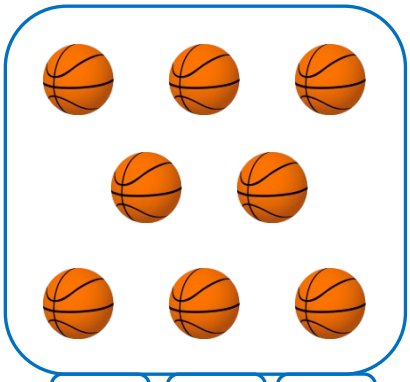

8 | 9 | 10

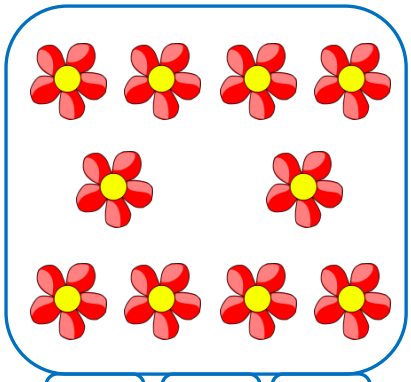

9 | 10 | 11

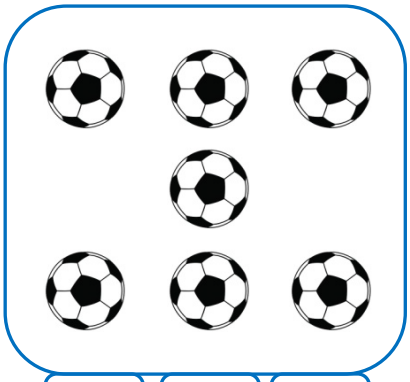

6 | 7 | 8

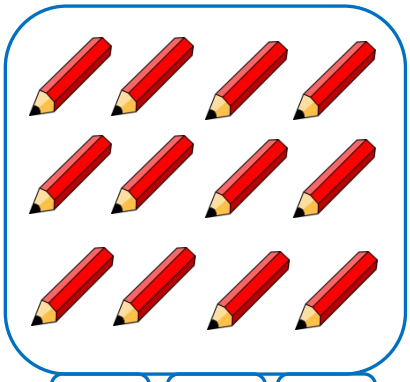

10 | 11 | 12

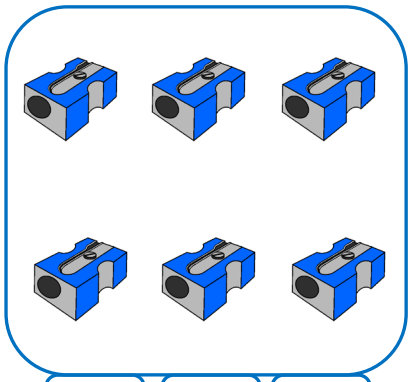

6 | 7 | 8

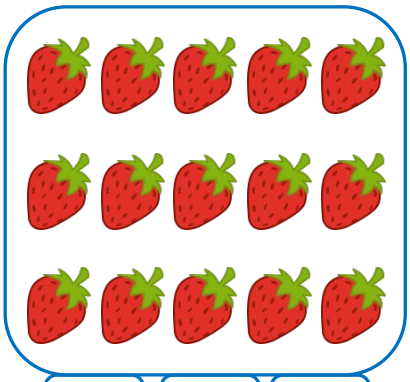

14 | 15 | 16

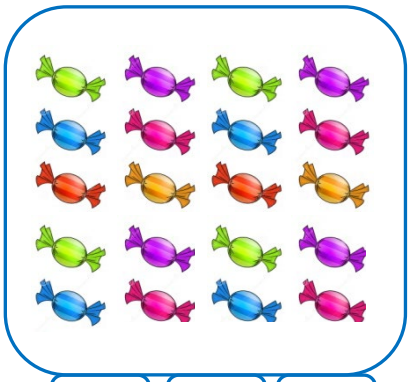

18 | 19 | 20

Aşağıda verilen sayılar kadar yıldız boyayınız.

16

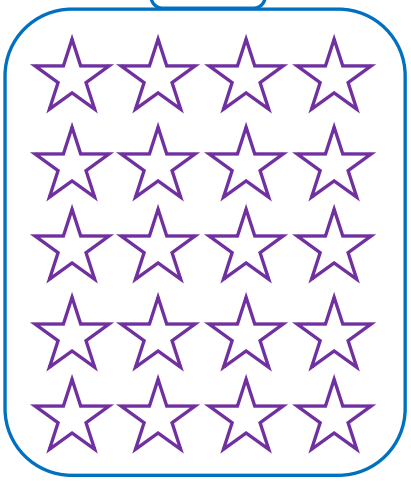

19

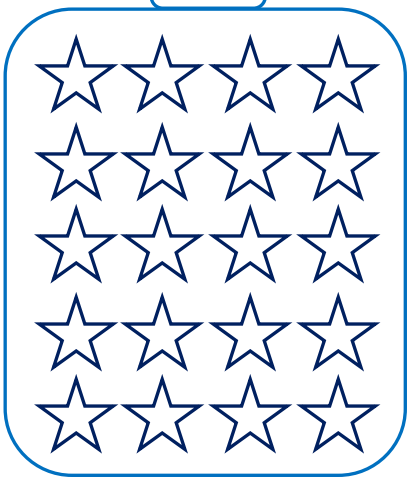

14

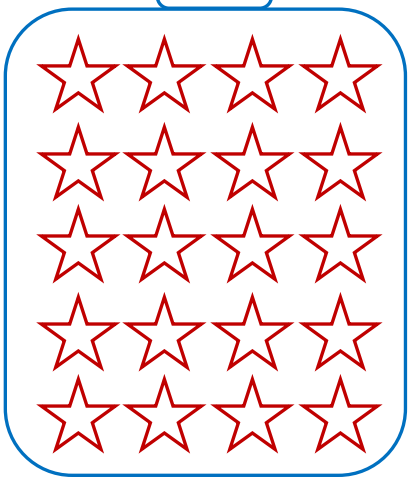

Verilen sayılardan önce ve sonra gelen sayıları yazalım.

	6			2	
	13			9	
	18			15	

Aşağıdaki sayılar arasında yer alan sayıları yazınız.

3		5	6		8
11		13	14		16
9		11	18		20