Ad Soyadı	ÇEVRE ETKİNLİĞİ	Veli imzası

Verilen şekillerin çevrelerini hesaplayın.

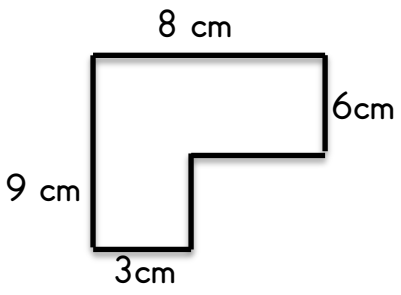

Ç: .....

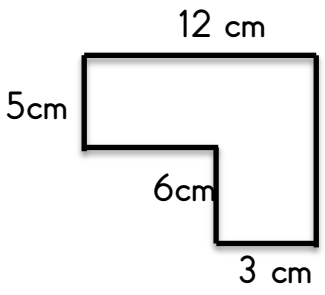

Ç: .....

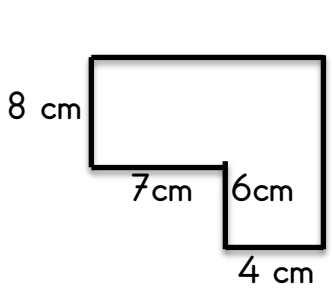

Ç: .....

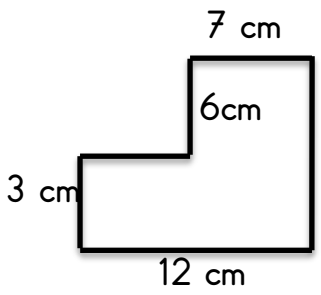

Ç: .....

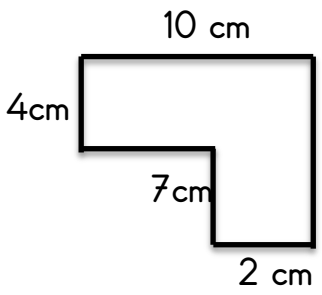

Ç: .....

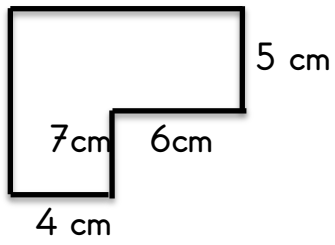

Ç: .....

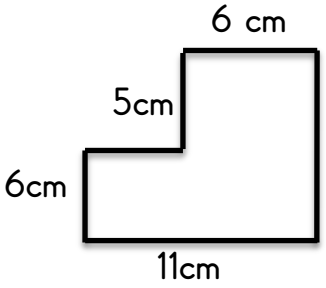

Ç: .....

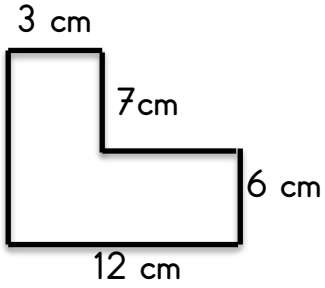

Ç: .....

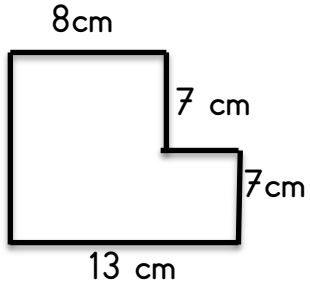

Ç: .....

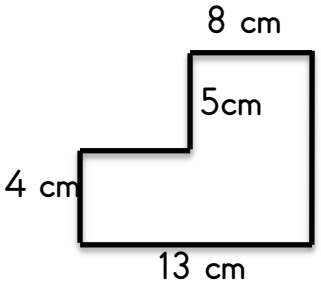

Ç: .....

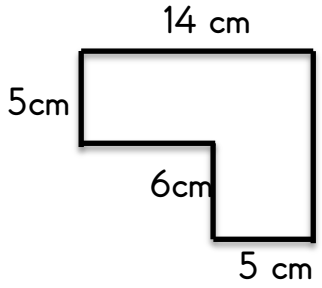

Ç: .....

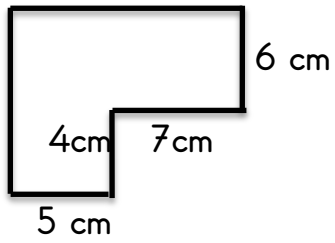

Ç: .....

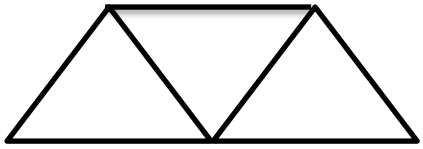

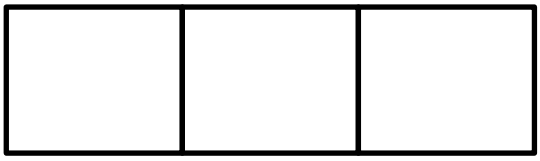

Yukarıdaki şeklin çevresi 25 cm ise bir üçgenin çevresi kaç cm'dir?

Yukarıdaki şeklin çevresi 56 cm ise bir karenin çevresi kaç cm olur?

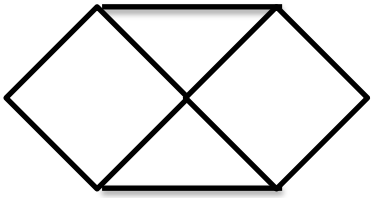

Yukarıda bir eşkenar üçgenin çevresi 30 cm ise şeklin çevresi kaç cm'dir?

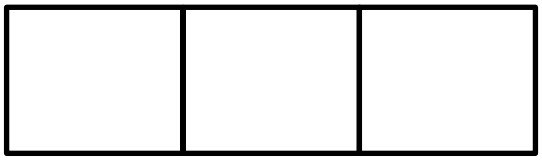

Yukarıda bir karenin çevresi 40 cm ise şeklin çevresi kaç cm olur?

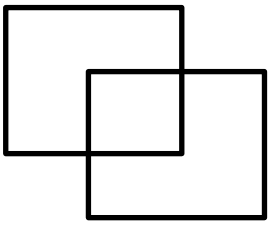

Yukarıda küçük karenin çevresi 20 cm şeklin çevresi kaç cm'dir?

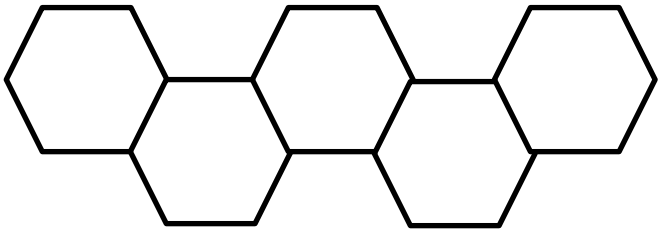

Yukarıda bir düzgün altıgenin çevresi 42 cm ise şeklin çevresi kaç cm olur?

Mahmut ÇÜRÜK