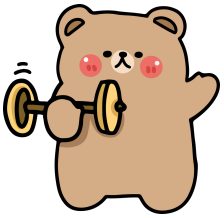

1.SINIF GEOMETRİK ŞEKİLLER

KES YAPIŞTIR

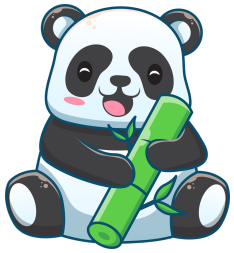

Aşağıdaki kutulara eşleşen şekilleri kesip yapıştırın.

@gunes_ogretmenle_etkinliker

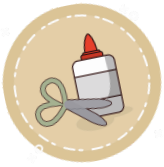

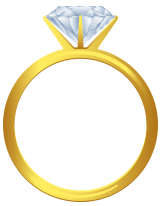	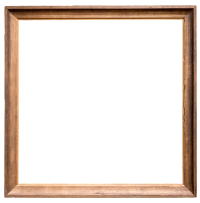	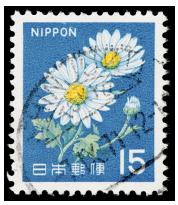	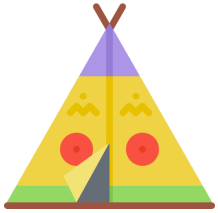
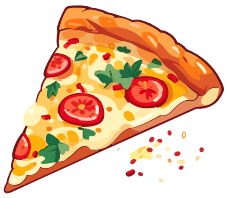	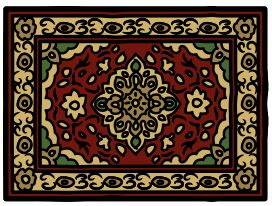	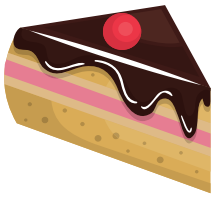	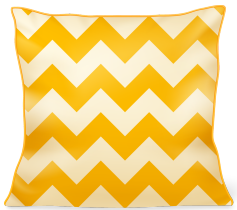
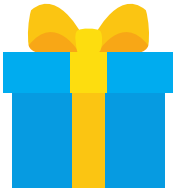	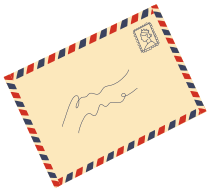	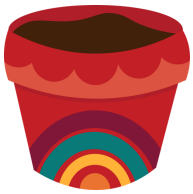	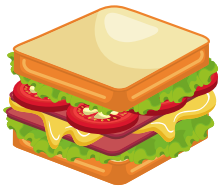

@gunes_ogretmenle_etkinliker

GEOMETRİK ŞEKİLLER

Aşağıda verilen geometrik şekillerin üzerinden geçin. Kenar ve köşe sayılarını yazın.

köşe sayısı | kenar sayısı | çiz

çember

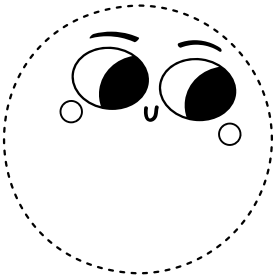

üçgen

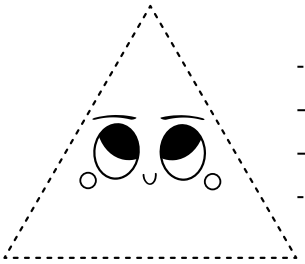

kare

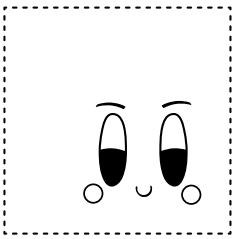

dikdörtgen

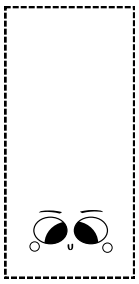

GEOMETRİK ŞEKİLLER

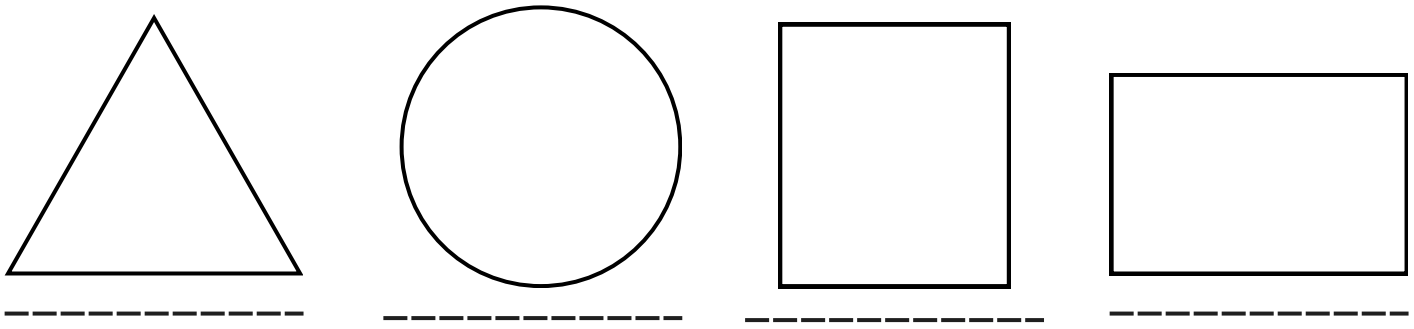

Aşağıdaki şekilleri istediğin kadar kullanarak aşağıdaki şeklin içine bir görsel çiziniz.

@gunes_ogretmenle_etkinliker

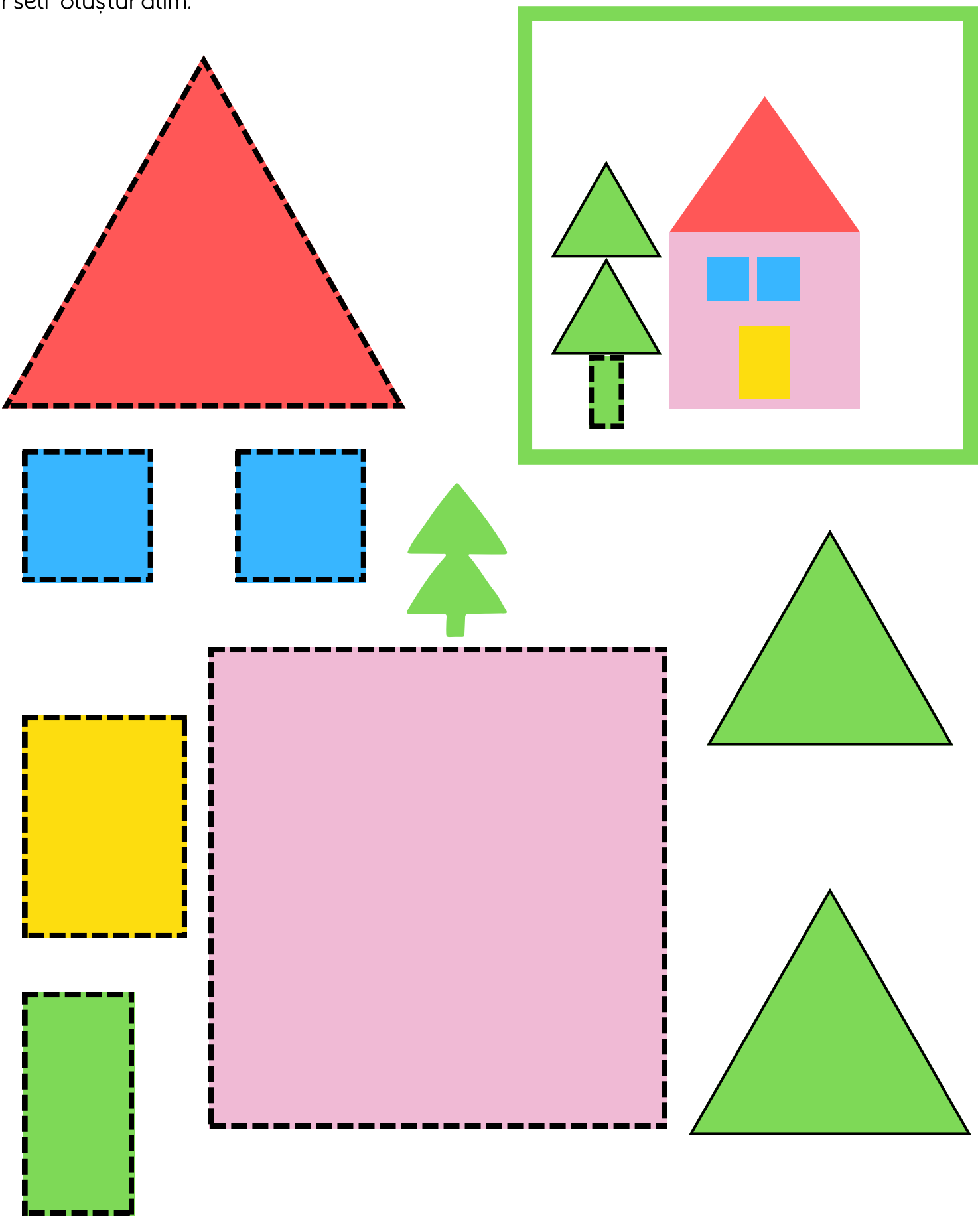

Aşağıda verilen geometrik şekilleri keselim , yapıştıralım ve çerveve içindeki görseli oluşturalım.

@gunes_ogretmenle_etkinliker

GEOMETRİK ŞEKİLLER

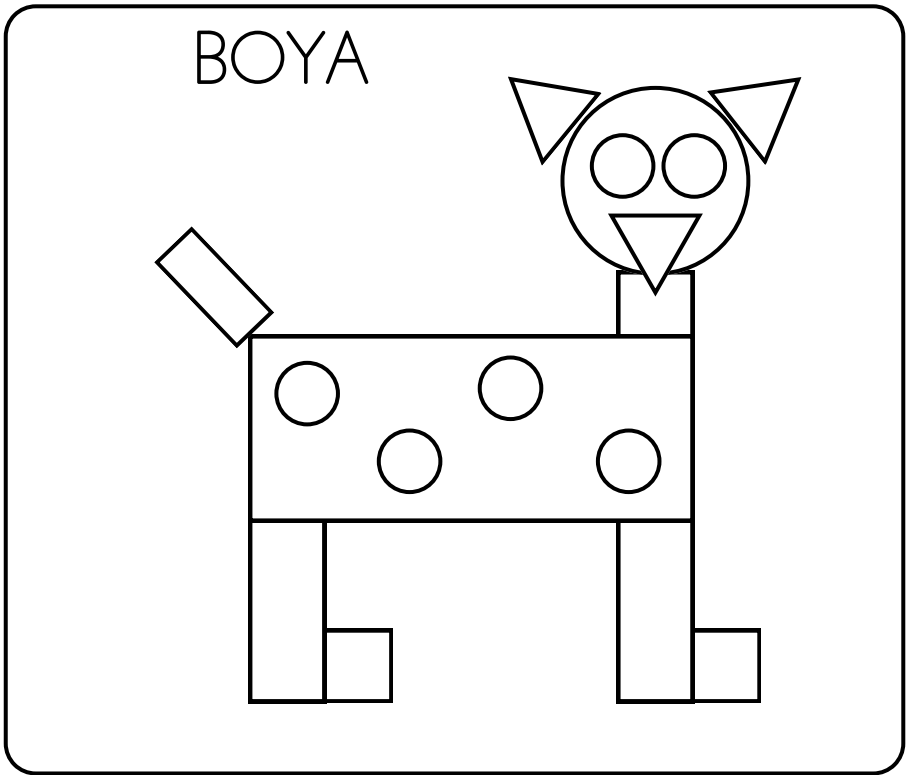

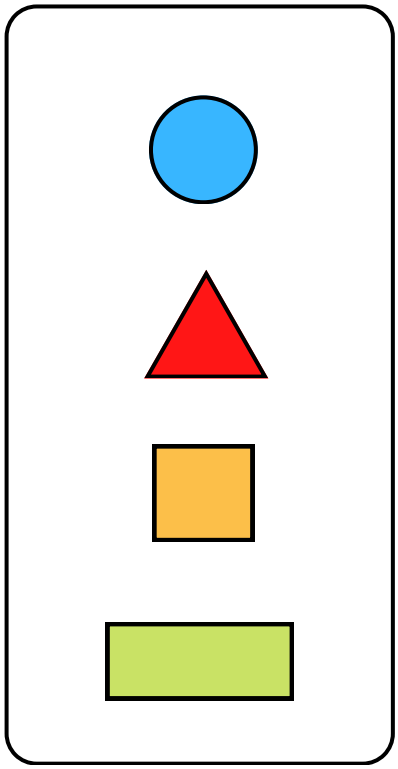

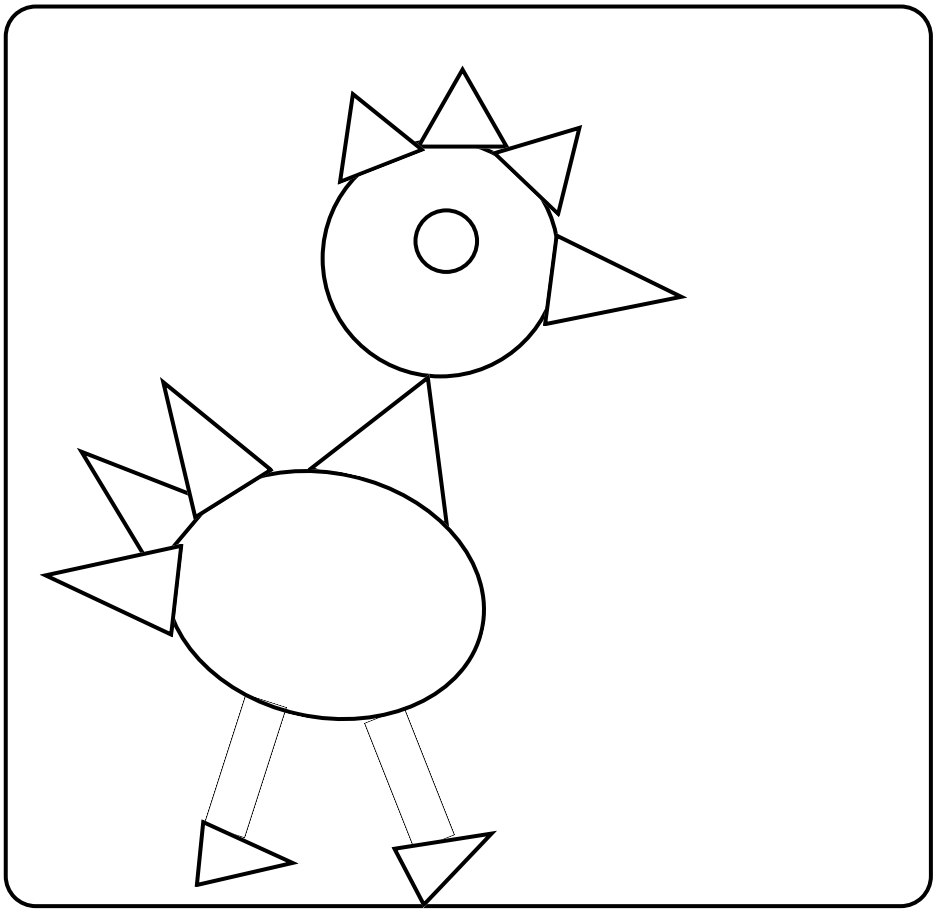

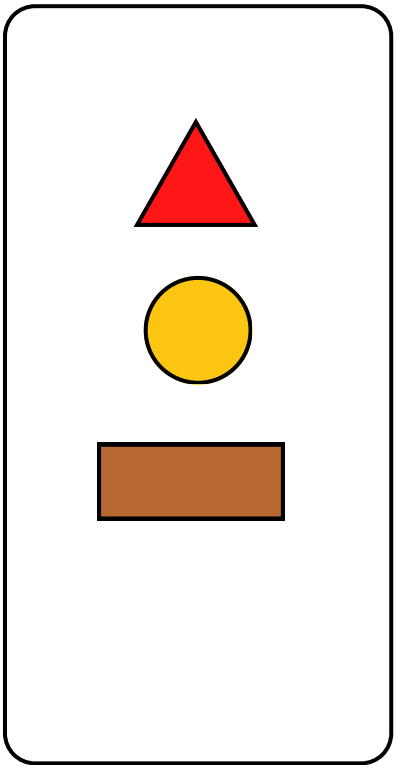

Aşağıda verilen görselleri yanda verilen geometrik şekillerdeki renklere göre boyayalım.

@gunes_ogretmenle_etkinliker

GEOMETRİK CİSİMLER

Etrafımızdaki birçok eşyaa farklı şekillere benzer.
Bu şekillerin adlarını, özelliklerini öğrenelim.

KARE

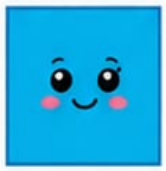

4 eşit kenarı ve 4 köşesi vardır. Bütün kenarları eşittir.

4 kenar — 4 köşe

DİKDÖRTGEN

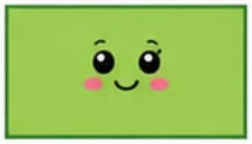

Karşılıklı kenarları eşittir. 4 kenarı ve 4 köşesi vardır.

4 kenar — 4 köşe

ÜÇGEN

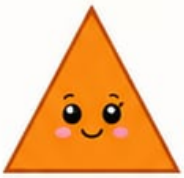

3 kenarı ve 3 köşesi vardır.

3 kenar — 3 köşe

DAİRE

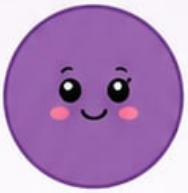

Köşesi yoktur. Düz kenarı yoktur. Yuvarlaktır.

0 kenar — 0 köşe

ÇEMBER

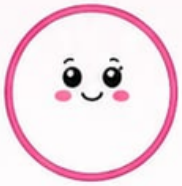

Köşesi yoktur. Düz kenarı yoktur. İçi boştur.

0 kenar — 0 köşe

SORULAR

1.

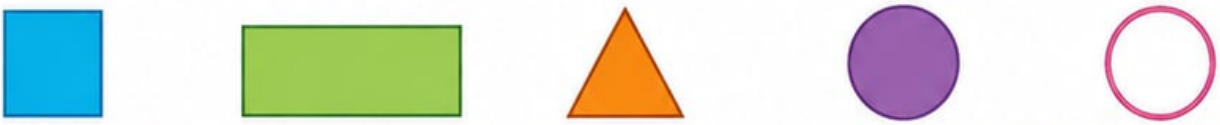

Aşağıdaki şekillerin adlarını yazınız.

....

2. Aşağıdaki ifadeler doğru ise başına "D", yanlış ise "Y" yazınız.

- Kare'nin 4 kenarı ve 4 köşesi vardır. ( )
- Üçgen'in 4 kenarı vardır. ( )
- Daire'nin köşesi yoktur. ( )
- Dikdörtgen'in karşılıklı kenarları eşittir. ( )
- Çember'in içi doludur. ( )
- Üçgen'in 3 köşesi vardır. ( )

3.

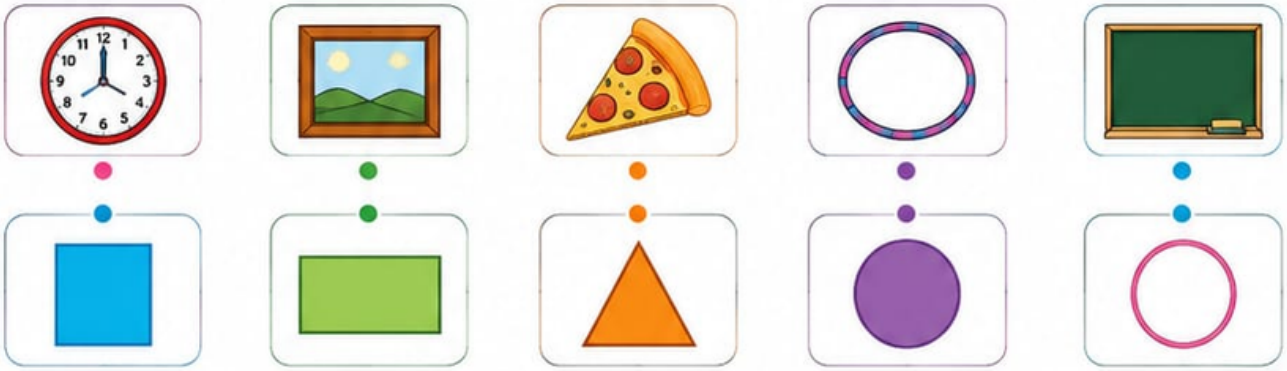

Aşağıdaki nesneleri hangi geometrik cisme benzediğine göre eşleştiriniz.

4.

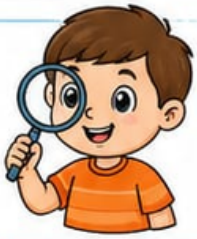

Etrafındaki eşyaları incele. Hangi geometrik cisimlere benzediklerini yaz.

.....

.....