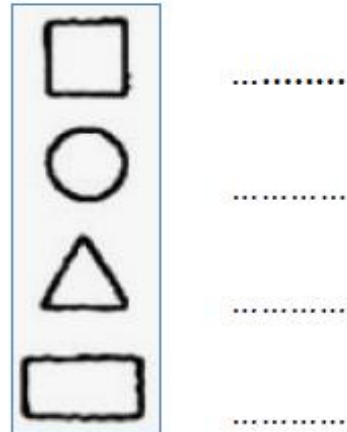



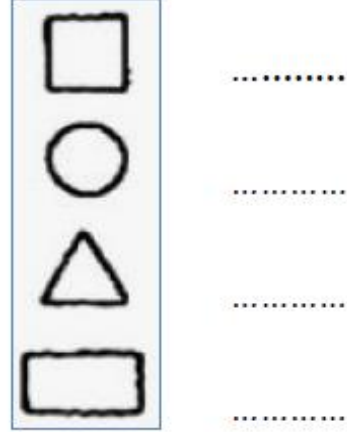




GEOMETRİK ŞEKİLLER ETKİNLİĞİ

Adı Soyadı.....

Veli İmzası.....

Verilen şekillerdeki geometrik şekillerin sayısını yanlarına yazın.






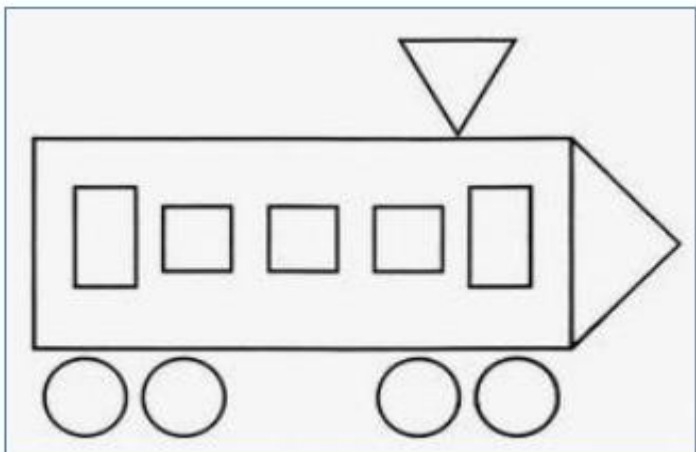
.....
.....
.....
.....



.....
.....
.....
.....



.....
.....
.....
.....



.....
.....
.....
.....