MATEMATİK

3 • SINIF

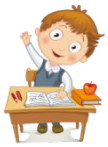

Adı Soyadı : .....

Numarası : .....

Konu: Dörtgen, Beşgen, Altıgen ve Sekizgen Ekinliği 2

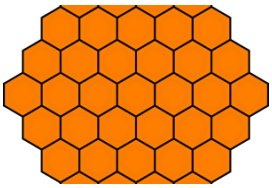

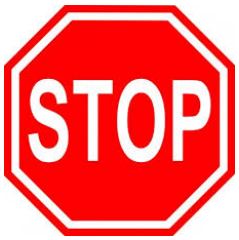

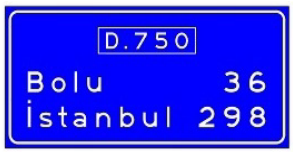

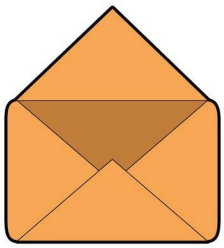

Aşağıdaki nesneler ile geometrik şekilleri eşleştirelim.

- Sekizgen
- Beşgen
- Altıgen
- Dörtgen

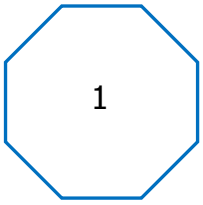

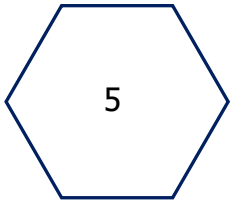

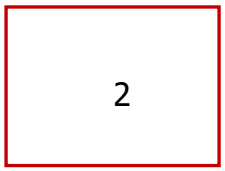

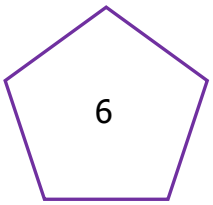

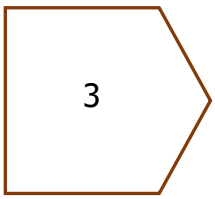

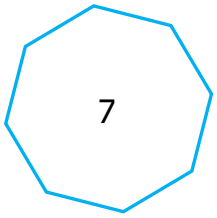

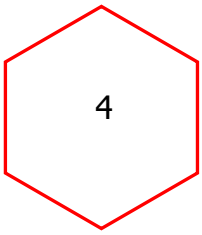

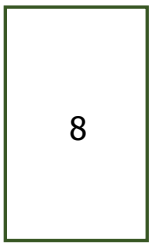

Aşağıdaki şekilleri kenar sayılarına göre tabloya sınıflandıralım.

Dörtgen	Beşgen	Altıgen	Sekizgen

Aşağıdaki kareli ve noktalı kağıtların altlarında yazılı olan geometrik şekilleri çiziniz.

Dörtgen | Beşgen | Altıgen | Sekizgen

Dörtgen | Beşgen | Altıgen | Sekizgen

Dörtgen | Beşgen | Altıgen | Sekizgen

Dörtgen | Beşgen | Altıgen | Sekizgen