MATEMATİK

1. SINIF

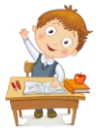

Adı Soyadı : .....

Numarası : .....

Konu: Sıvıları Ölçme Etkinliği 4

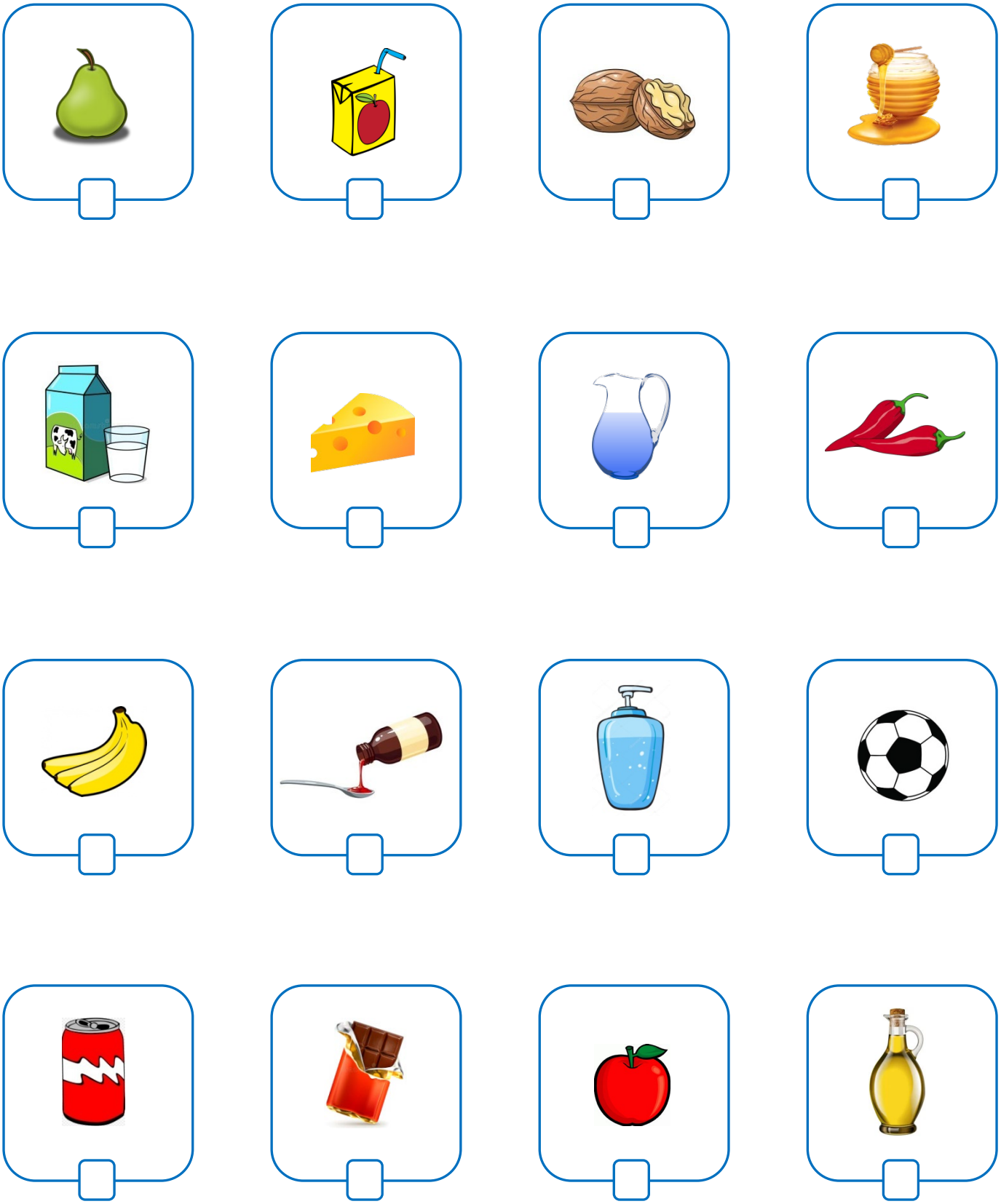

Aşağıdaki nesnelerden sıvı olanları işaretleyiniz.

Aşağıdaki kapları hangi ölçme kabıyla daha kısa sürede doldururuz. İşaretleyiniz.

1)

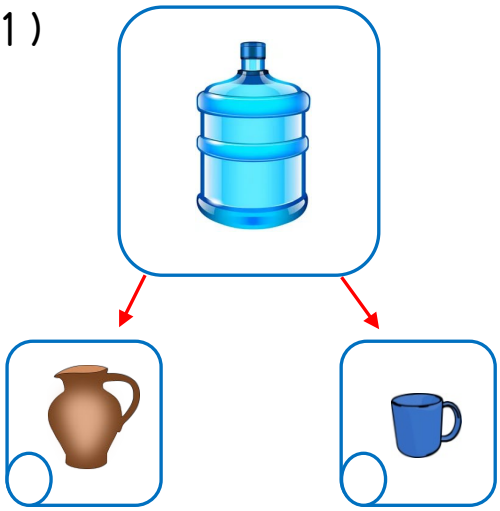

4)

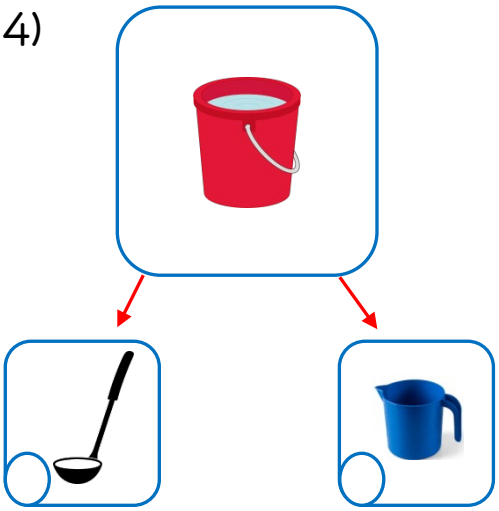

2)

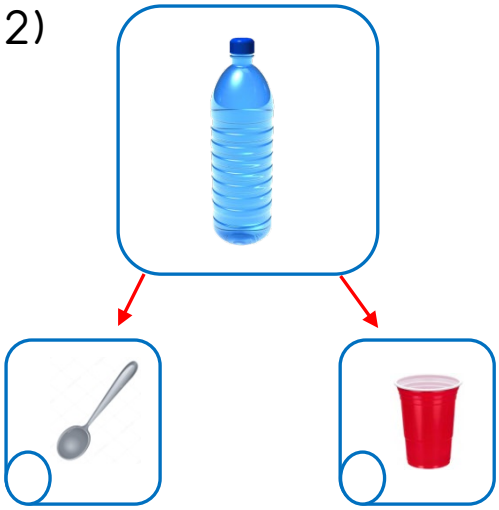

5)

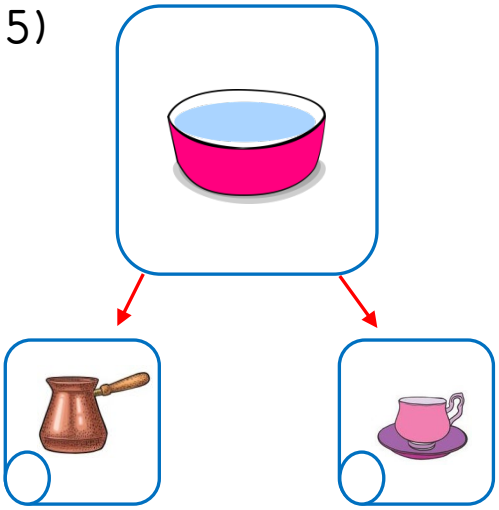

3)

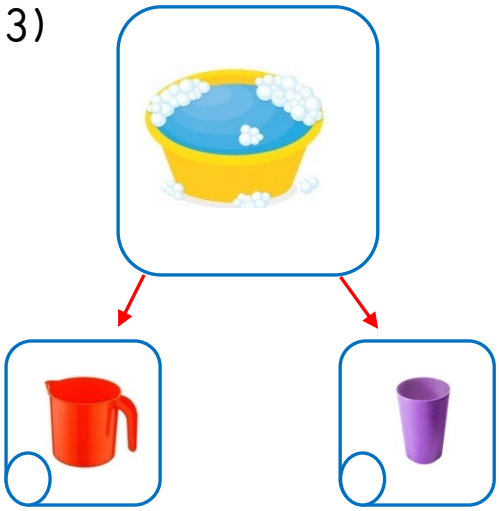

6)

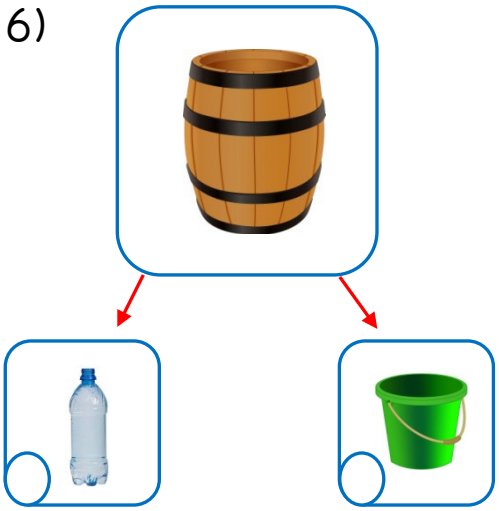

Aşağıdaki kaplarda verilen sıvı miktarlarını azdan çoğa doğu sıralayınız.

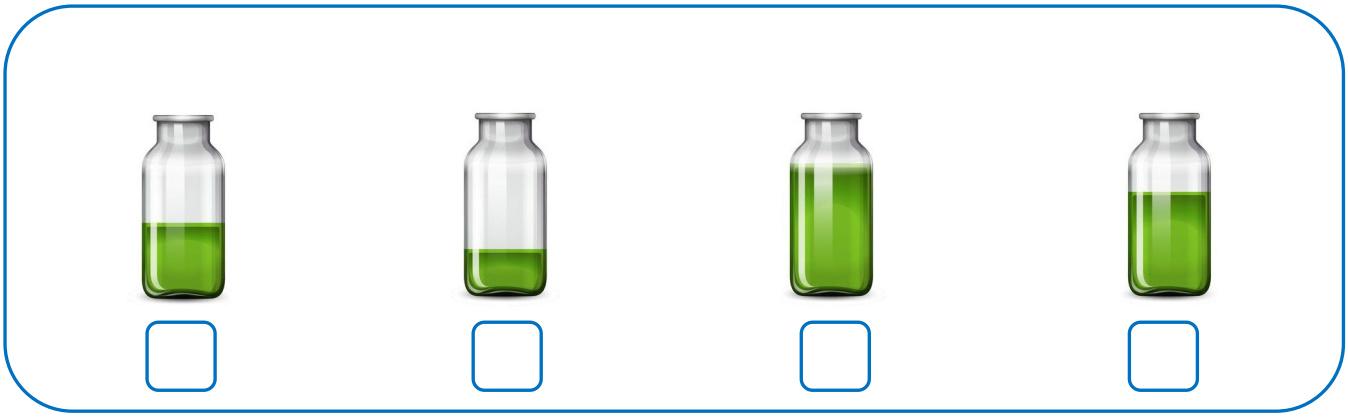

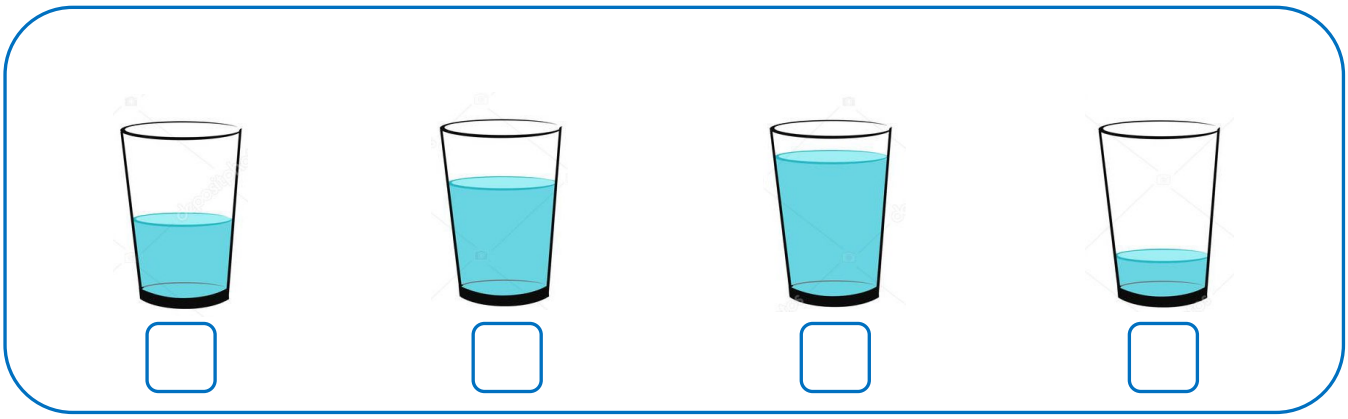

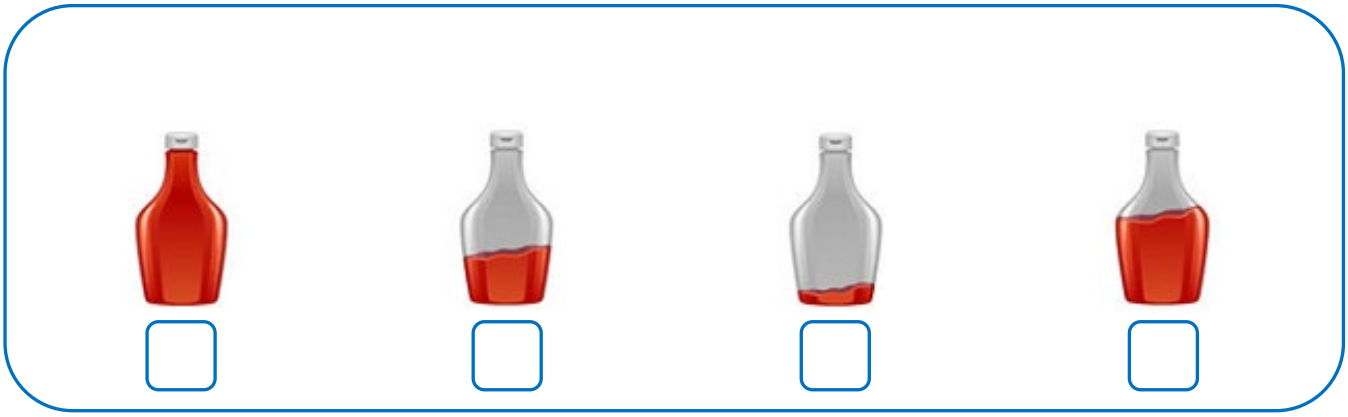

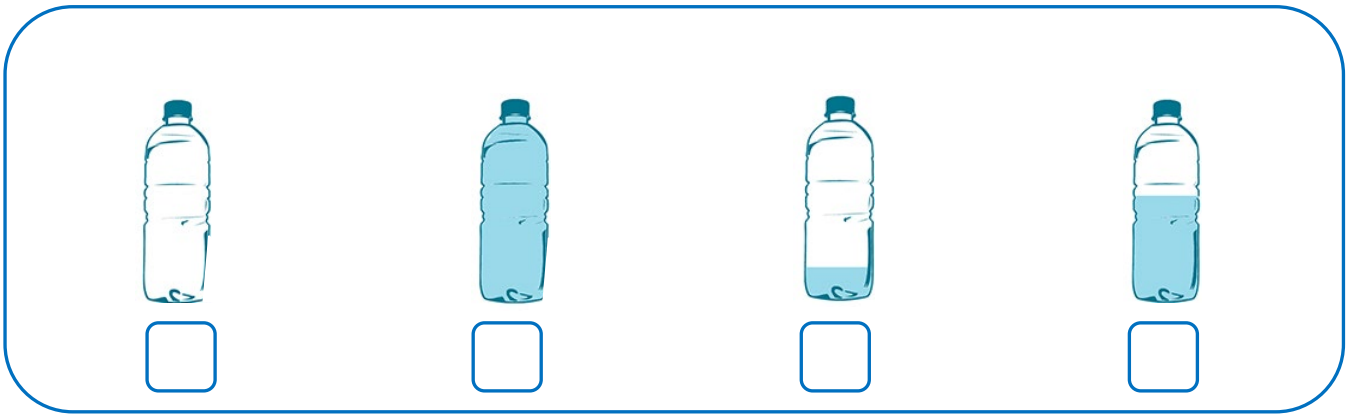

Aşağıdaki nesnelere bakarak örnekteki gibi "daha az, daha çok" ifadelerinden uygun olanıyla doldurunuz.

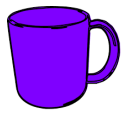
bardak

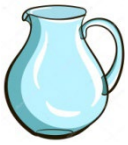
sürahi

Bardak, sürahiden daha az su alır.

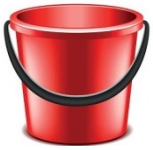
kova

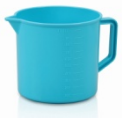
maşrapa

Kova, maşrapadan ..... su alır.

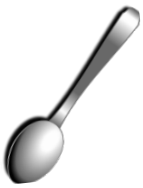
kaşık

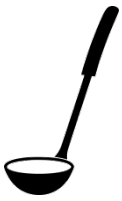
kepçe

Kaşık, kepçeden ..... su alır.

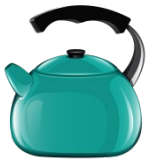
demlik

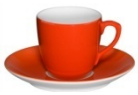
fincan

Demlik, fincandan ..... su alır.

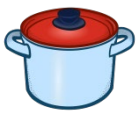
tencere

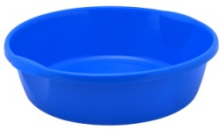
leğen

Tencere, leğenden ..... su alır.